25.1.21

TBAT find the difference

1.

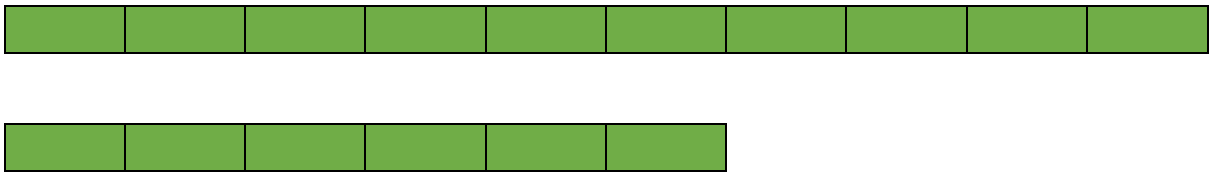

What is the difference between 10 and 6?

The difference between 10 and 6 is.....

2.

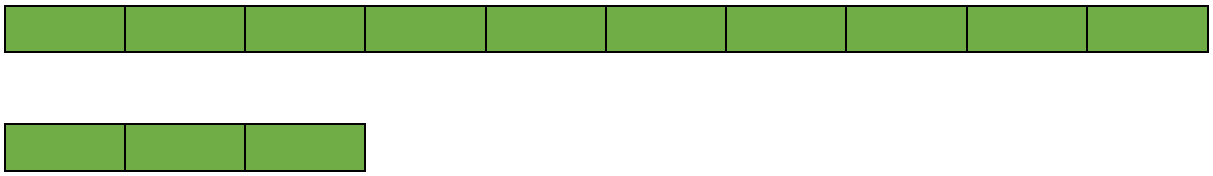

What is the difference between 10 and 3?

The difference between 10 and 3 is.....

3.

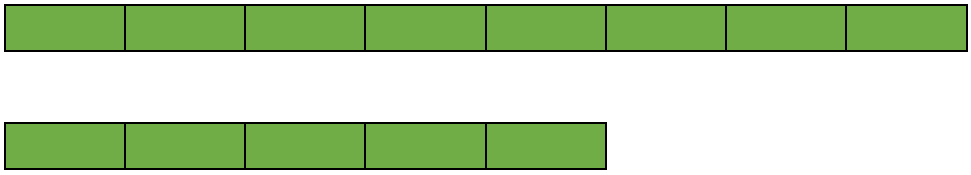

What is the difference between 8 and 5?

The difference between 8 and 5 is.....

4.

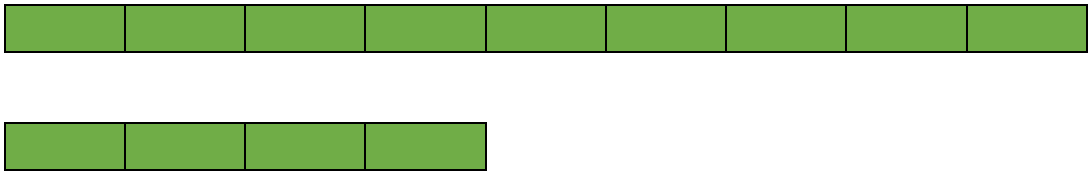

What is the difference between 9 and 4?

The difference between 9 and 4 is.....